Brilliance Tuition Centre, Redbank Plains

MATHS WORKSHEETS- PERCENTAGES- BASICS OF PERCENTAGES

Calculate the percentage of the shaded region for each figure.

1)

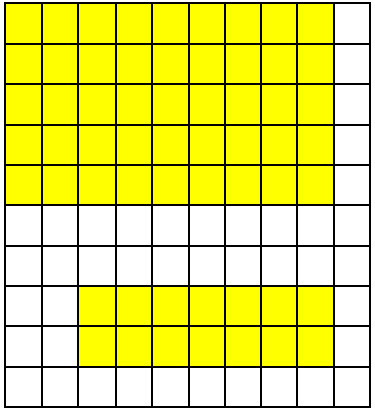

Answer:

2)

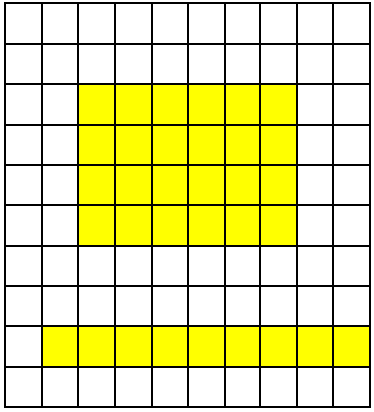

Answer:

3)

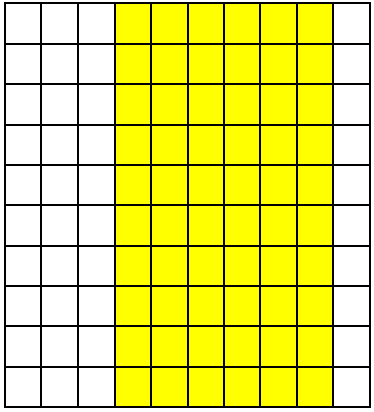

Answer:

4)

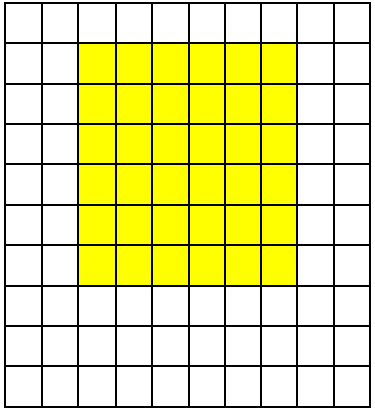

Answer:

5)

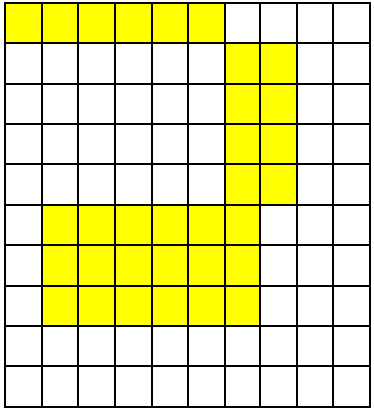

Answer:

6)

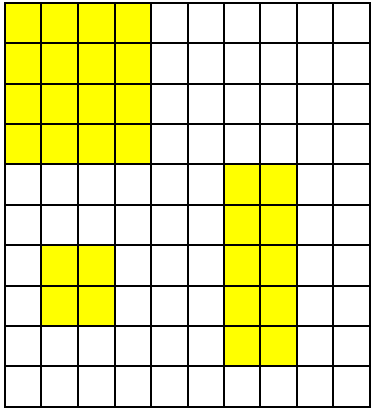

Answer:

7)

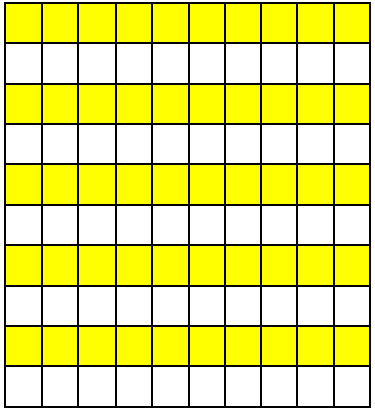

Answer:

8)

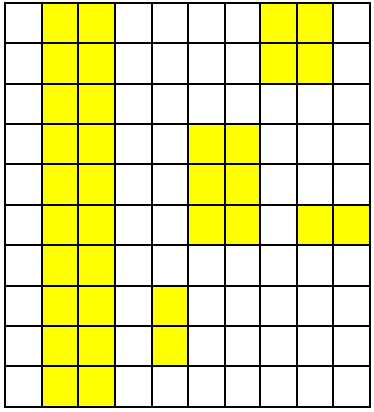

Answer:

9)

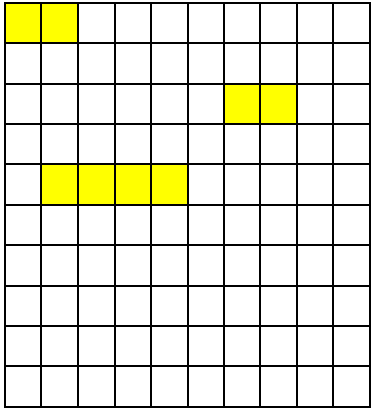

Answer:

MATHS WORKSHEETS- PERCENTAGES- BASICS OF PERCENTAGES

Answer Key:

1) 59%

2) 33%

3) 60%

4) 36%

5) 32%

6) 30%

7) 50%

8) 34%

9) 8%