MATHS WORKSHEETS- GEOMETRY- SHAPES -SIDES AND CORNERS

Fill in the table below:

Shape	Name of the Shape	Sides	Corners
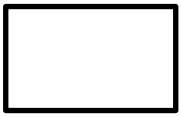			
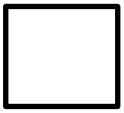			
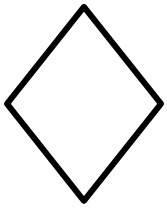			
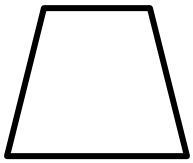			
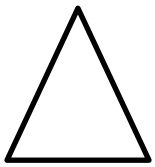			
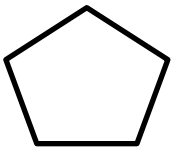			
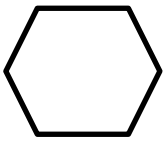			

MATHS WORKSHEETS- GEOMETRY- SHAPES & NUMBER OF SIDES

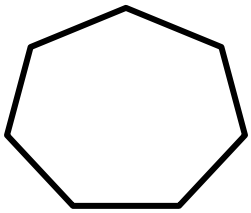			
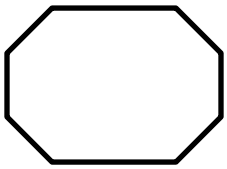			

MATHS WORKSHEETS- GEOMETRY- SHAPES & NUMBER OF SIDES

Answer Key:

Shape	Name of the Shape	Sides	Corners
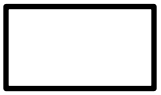	Rectangle	4	4
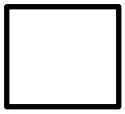	Square	4	4
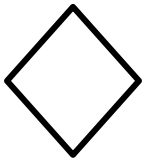	Rhombus	4	4
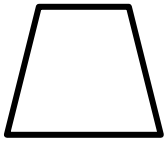	Trapezium	4	4
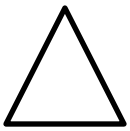	Triangle	3	3
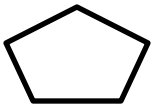	Pentagon	5	5
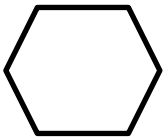	Hexagon	6	6
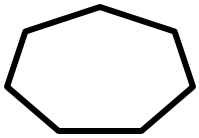	Heptagon	7	7
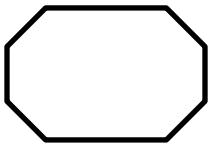	Octagon	8	8