Brilliance Tuition Centre, Redbank Plains

MATHS WORKSHEETS- GEOMETRY- COUNTING LINES OF SYMMETRY

Draw lines of symmetry of each shape. Write the number below.

1.

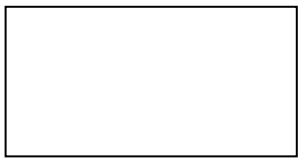

Answer:

2.

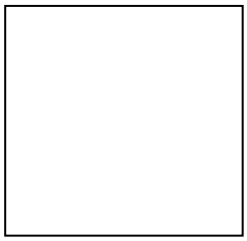

Answer:

3.

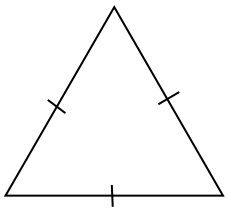

Answer:

4.

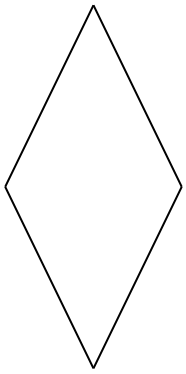

Answer:

5.

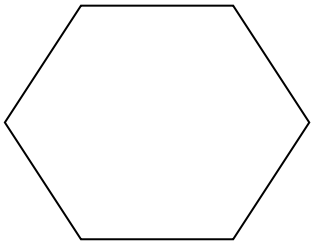

Answer:

6.

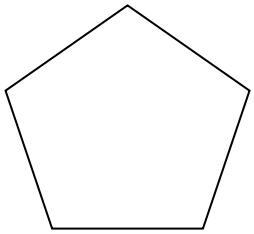

Answer:

7.

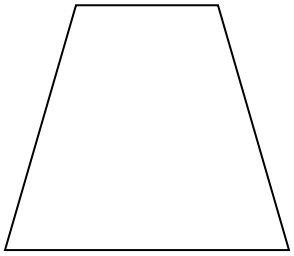

Answer:

8.

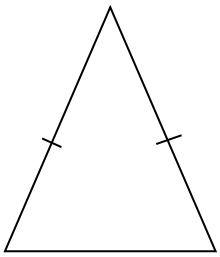

Answer:

9.

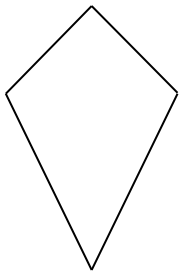

Answer:

MATHS WORKSHEETS- GEOMETRY- COUNTING LINES OF SYMMETRY

Answer Key:

1. 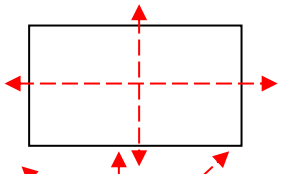

2 (Rectangle)

2. 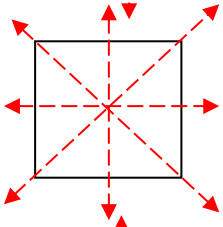

4 (Square)

3. 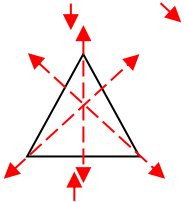

3 (Equilateral triangle)

4. 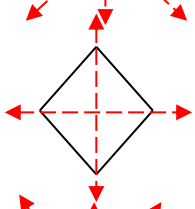

2 (Rhombus)

5. 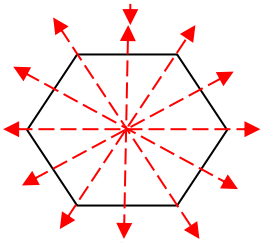

6 (Hexagon)

6. 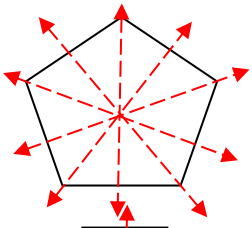

5 (Pentagon)

7. 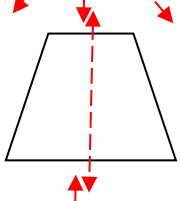

1 (Isosceles Trapezoid)

8. 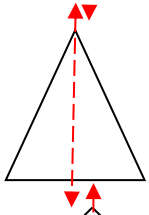

1 (Isosceles triangle)

9. 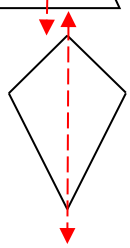

1 (Kite)