Brilliance Tuition Centre, Redbank Plains

MATHS WORKSHEETS – GEOMETRY – CONGRUENT OR SIMILAR SHAPES

Look at the shapes and find out if they are congruent or similar.

1.

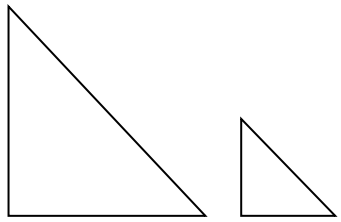

Answer:

2.

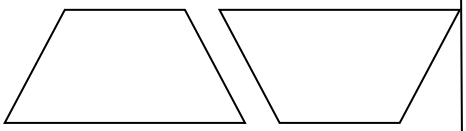

Answer:

3.

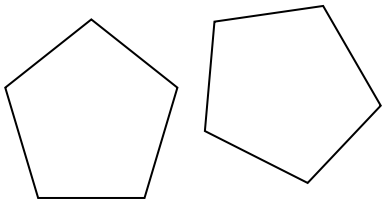

Answer:

4.

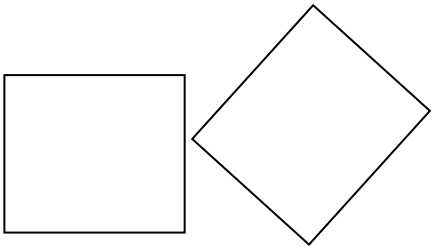

Answer:

5.

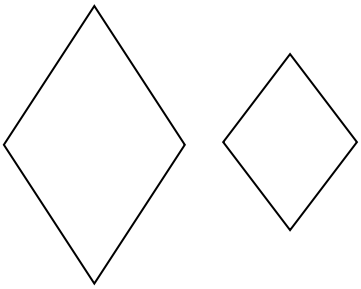

Answer:

6.

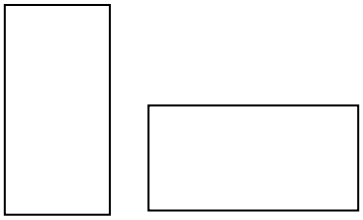

Answer:

7.

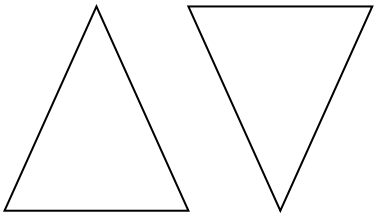

Answer:

8.

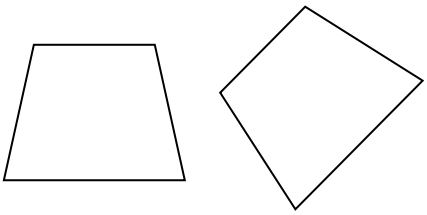

Answer:

9.

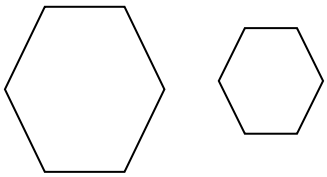

Answer:

MATHS WORKSHEETS – GEOMETRY – CONGRUENT OR SIMILAR SHAPES

Answer Key:

1)

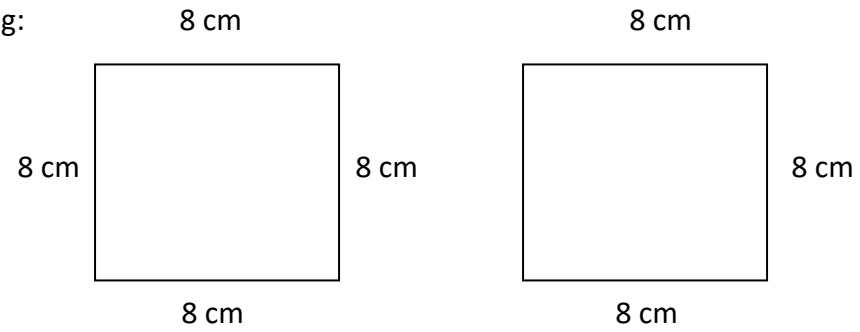

Congruent shapes: Figures with the same size and shape. Corresponding sides and angles are the same.

eg:

2)

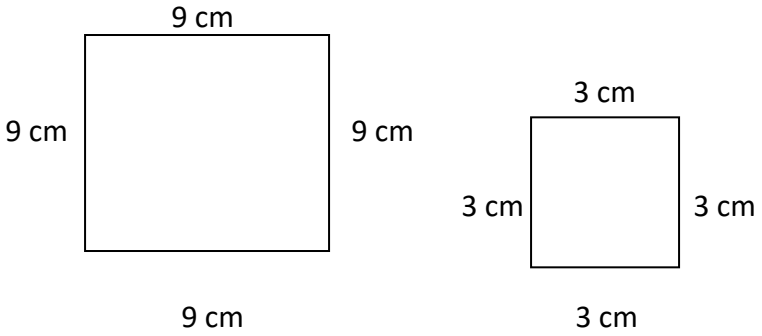

Similar shapes: Similar shapes have the same shape but may be different sizes.

eg:

<u>Congruent:</u> Same size, same shape, and same angles.

<u>Similar:</u> Same shape but different sizes.

Answer Key:

1) Similar
2) Congruent
3) Congruent
4) Congruent
5) Similar
6) Congruent
7) Congruent
8) Congruent
9) Similar